Year 1 Spring 1 Maths Activity Mat 5

Section 1

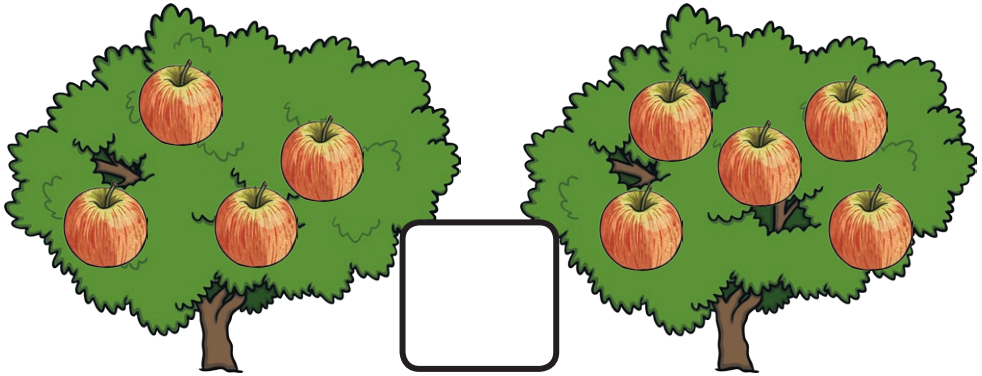

How many apples are there altogether?

Section 2

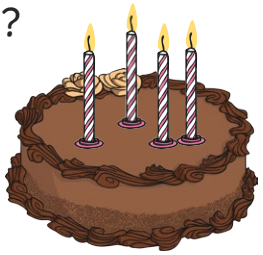

Maddie has 4 candles. She needs 9.

How many more does she need?

Section 3

Which shape has only one side?

Section 4

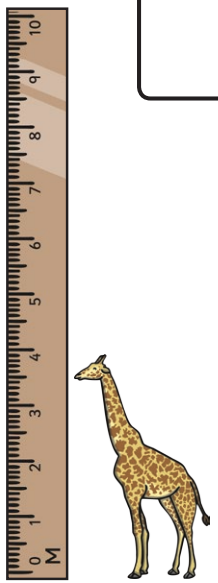

How tall is the giraffe?

Section 5

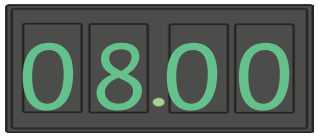

What will the time be in 3 hours?

Section 6

What is double 4?

Section 7

Make the highest number you can with these digits.

2 7

Section 8

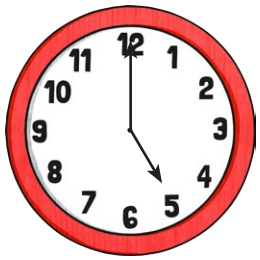

What time is on the clock?

REGENT STUDIES
Focused education on life's walk!
www.regentstudies.com

Year 1 Spring 1 Maths Activity Mat 5 Answers

Section 1

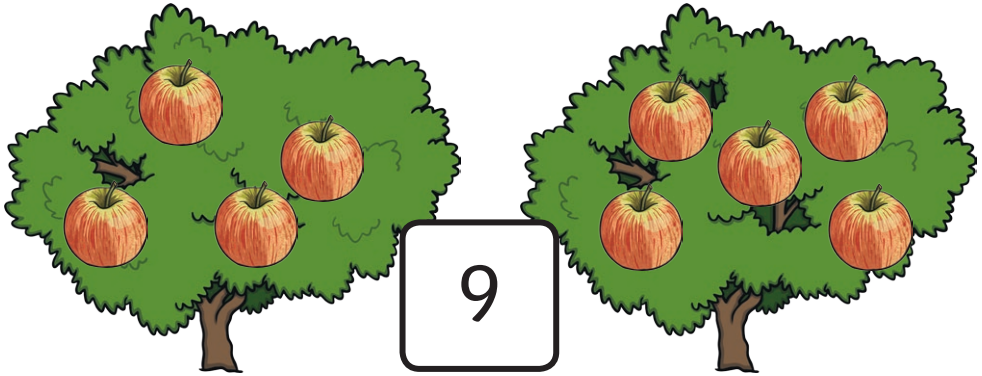

How many apples are there altogether?

9

Section 2

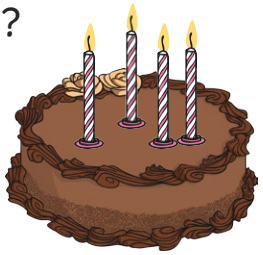

Maddie has 4 candles. She needs 9.

How many more does she need?

5

Section 3

Which shape has only one side?

circle

Section 4

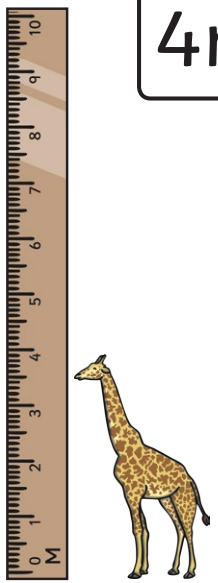

How tall is the giraffe?

4m

Section 5

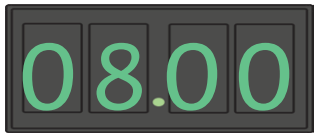

What will the time be in 3 hours?

11am

Section 6

What is double 4?

8

Section 7

Make the highest number you can with these digits.

2 7

72

Section 8

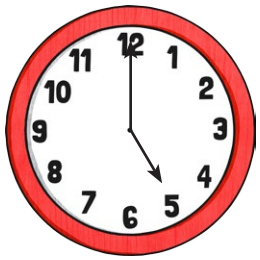

What time is on the clock?

5 o'clock

REGENT STUDIES
Focused education on life's walk!
www.regentstudies.com

Year 1 Spring 1 Maths Activity Mat 5

Section 1

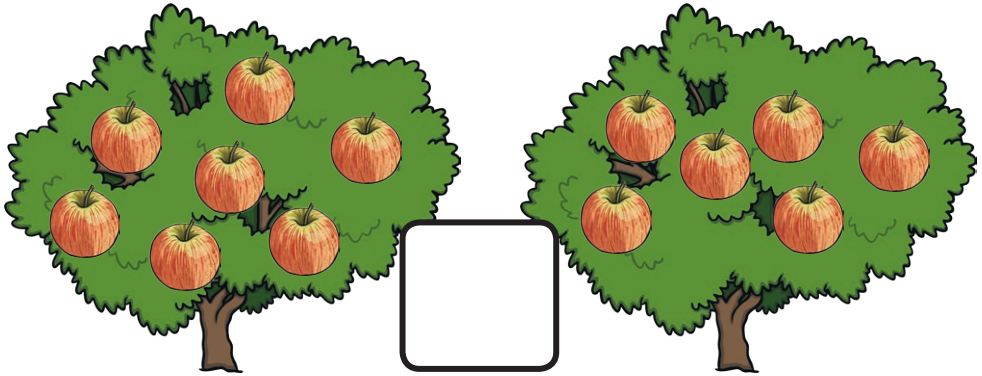

How many apples are there altogether?

Section 2

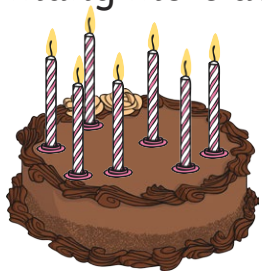

Toby has 7 candles. He needs 13.

How many more does he need?

Section 3

Which shape has four sides, all the same length?

Section 4

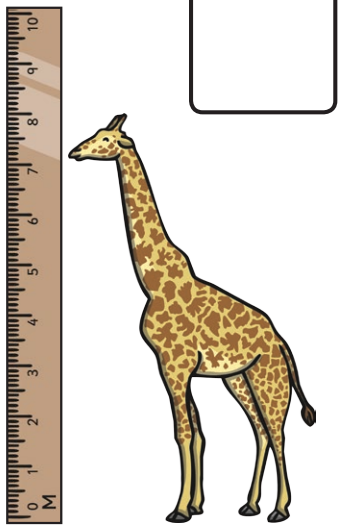

How tall is the giraffe?

Section 5

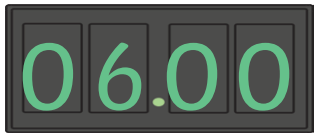

What will the time be in 5 hours?

Section 6

What is double 9?

Section 7

Make the highest number you can with these digits.

2 3 6

Section 8

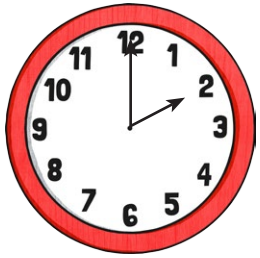

What time is on the clock?

REGENT STUDIES
Focused education on life's walk!
www.regentstudies.com

Year 1 Spring 1 Maths Activity Mat 5 Answers

Section 1

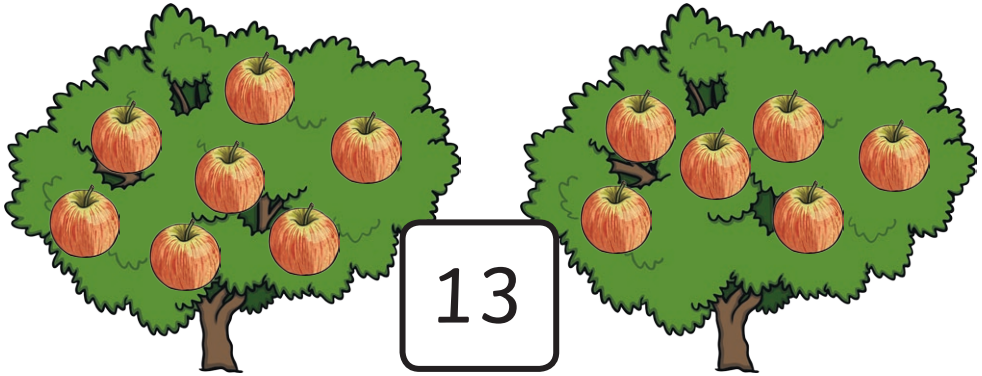

How many apples are there altogether?

13

Section 2

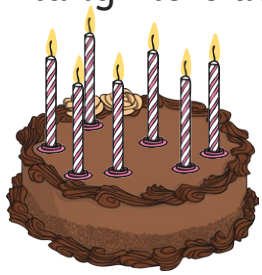

Toby has 7 candles. He needs 13.

How many more does he need?

6

Section 3

Which shape has four sides, all the same length?

square

Section 4

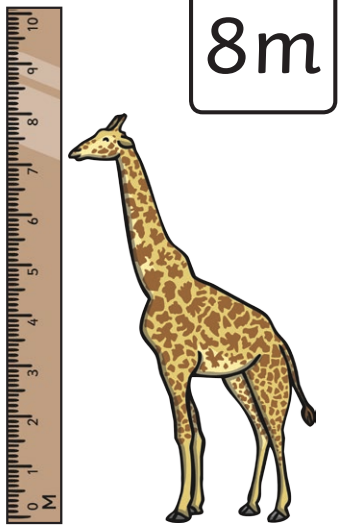

How tall is the giraffe?

8m

Section 5

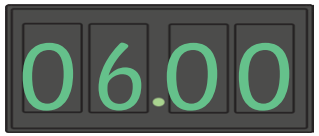

What will the time be in 5 hours?

11am

Section 6

What is double 9?

18

Section 7

Make the highest number you can with these digits.

2 3 6

632

Section 8

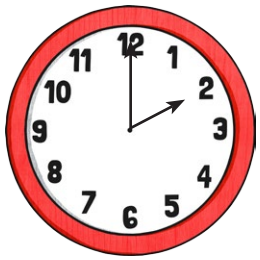

What time is on the clock?

2 o'clock

REGENT STUDIES
Focused education on life's walk!
www.regentstudies.com

Year 1 Spring 1 Maths Activity Mat 5

Section 1

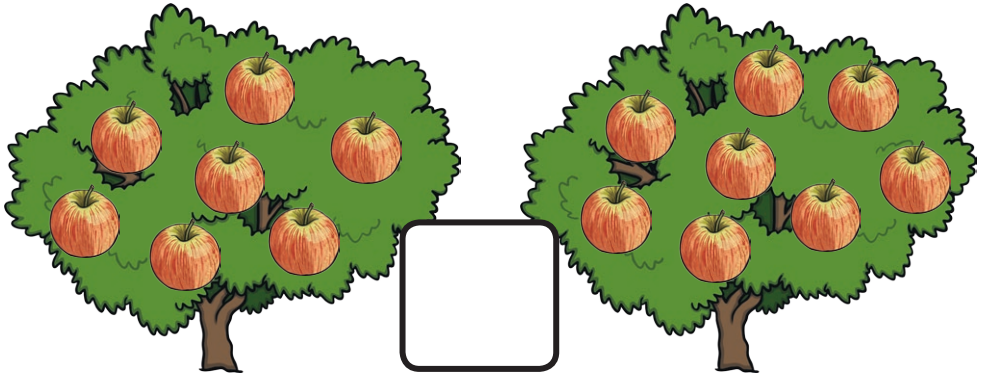

How many apples are there altogether?

Section 2

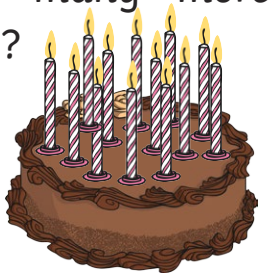

Sunnah has 13 candles. She needs 21.

How many more does she need?

Section 3

Which shape has five sides?

Section 4

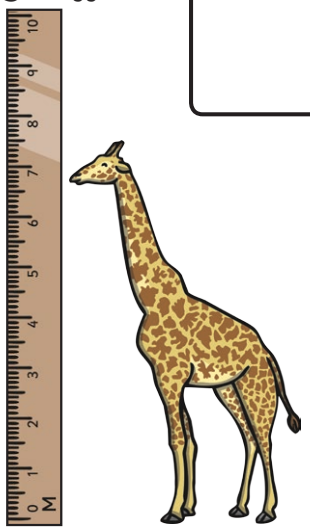

How tall is the giraffe?

Section 5

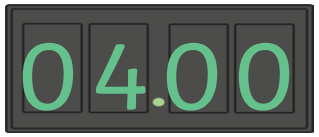

What will the time be 4 $\frac{1}{2}$ hours?

Section 6

What is double 20?

Section 7

Make the highest number you can with these digits.

1 8 4

Section 8

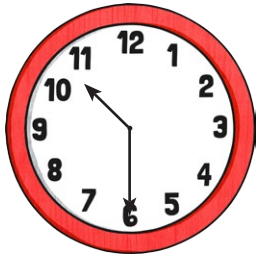

What time is on the clock?

REGENT STUDIES
Focused education on life's walk!
www.regentstudies.com

Year 1 Spring 1 Maths Activity Mat 5 Answers

Section 1

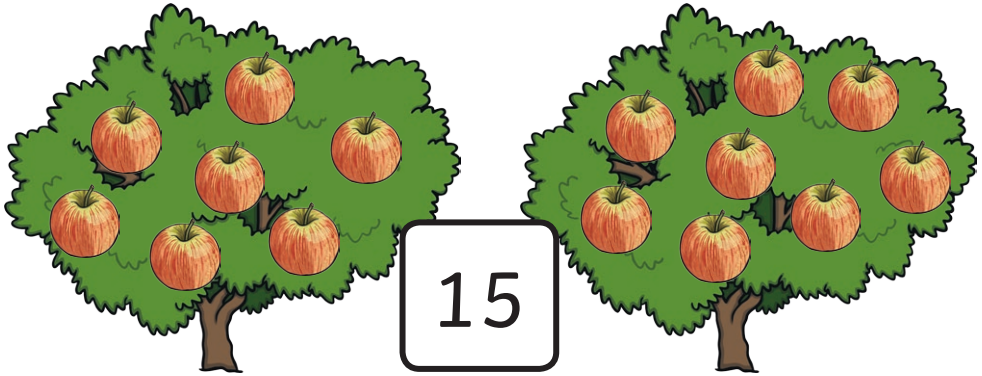

How many apples are there altogether?

15

Section 2

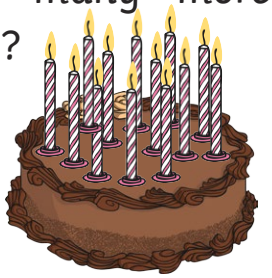

Sunnah has 13 candles. She needs 21.

How many more does she need?

8

Section 3

Which shape has five sides?

pentagon

Section 4

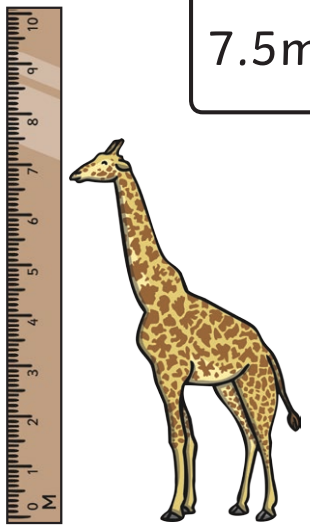

How tall is the giraffe?

7.5m

Section 5

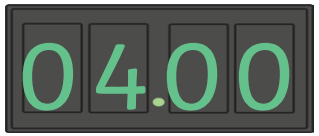

What will the time be 4 $\frac{1}{2}$ hours?

8:30am

Section 6

What is double 20?

40

Section 7

Make the highest number you can with these digits.

1 8 4

841

Section 8

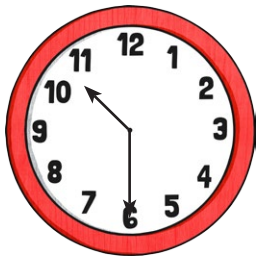

What time is on the clock?

half past 10

REGENT STUDIES
Focused education on life's walk!
www.regentstudies.com